Welcome to Maths

This session will begin at 011:20 am

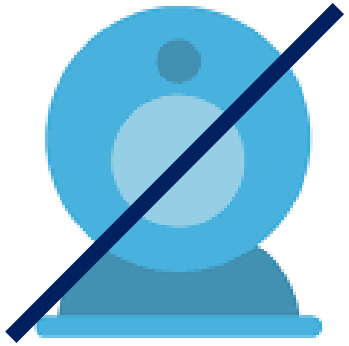

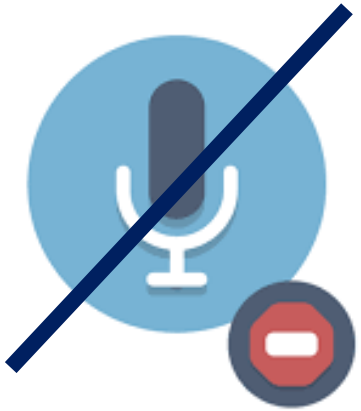

Turn your camera and microphone **off** please

LI: I will know how to draw, identify, name and write fractions.

Key words:

1. Denominator
2. Numerator
3. Vinculum
4. Parts
5. Equal parts
6. Represent
7. Congruent

LI: I will know how to draw, identify, name and write fractions.

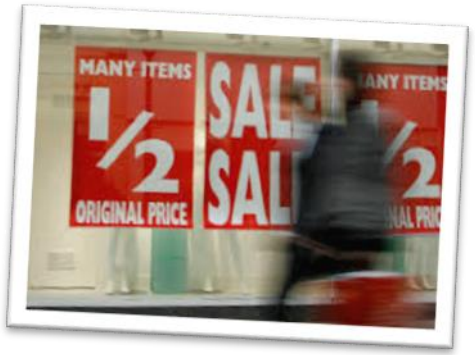

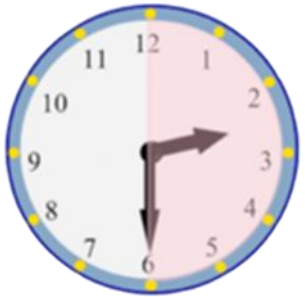

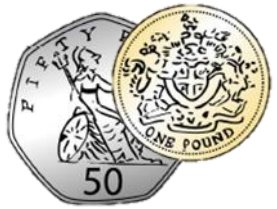

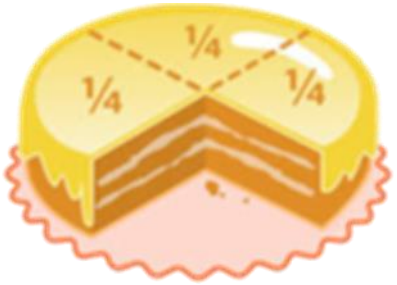

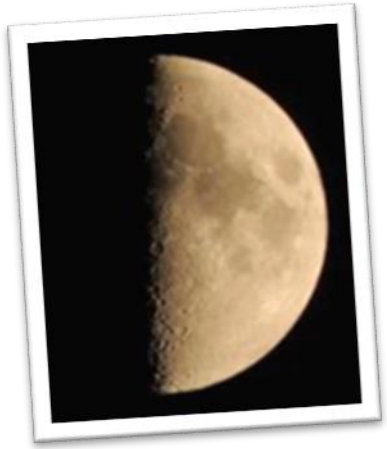

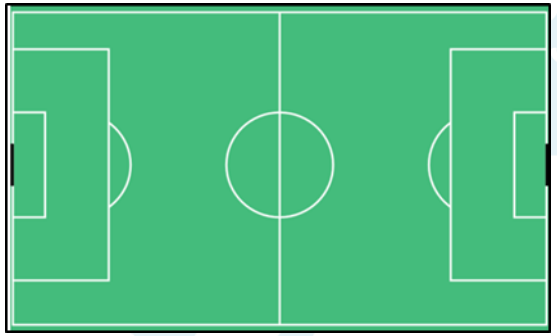

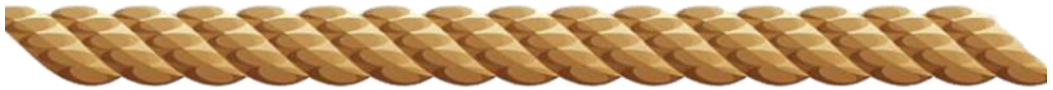

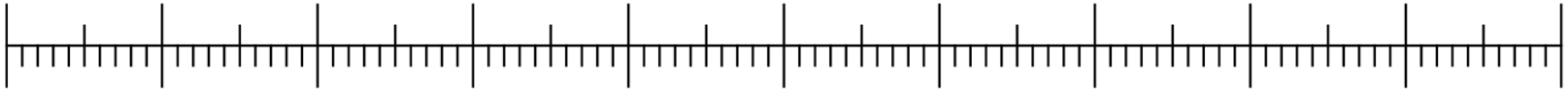

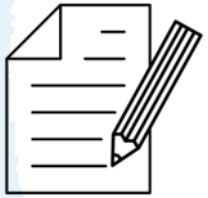

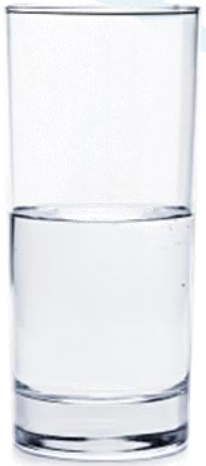

When are fractions used?

LI: I will know how to draw, identify, name and write fractions.

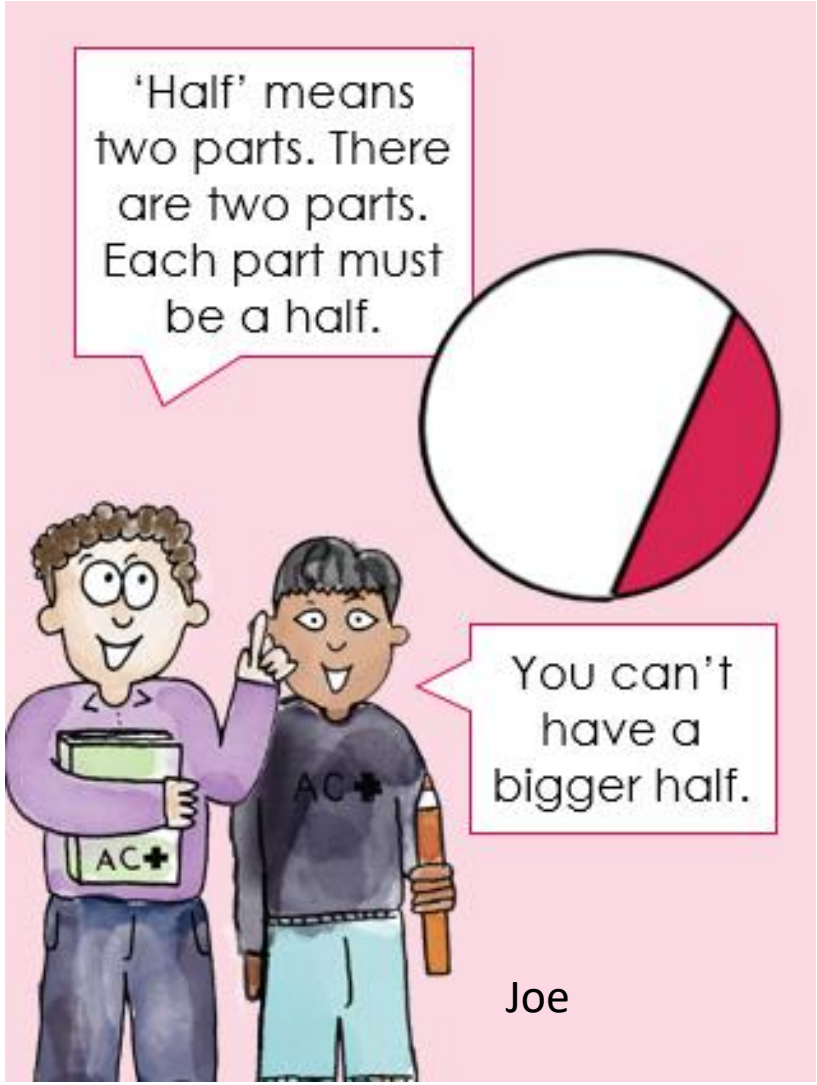

Sam

Joe

1. Joe is correct because……

2. Sam is correct because……

LI: I will know how to draw, identify, name and write fractions.

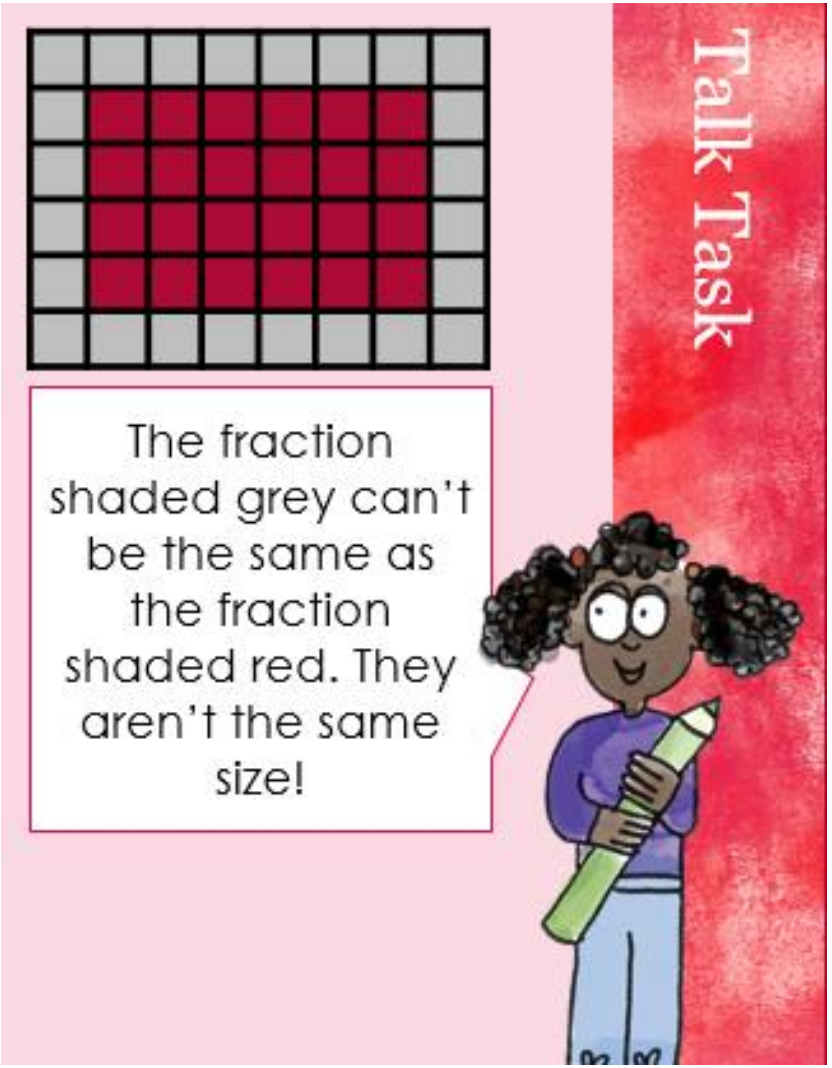

Tanya is correct because…

Tanya is incorrect because …..

LI: I will know how to draw, identify, name and write fractions.

Representing fractions

A fraction can be part of a whole

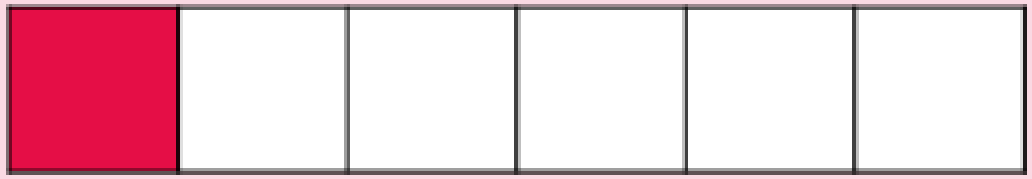

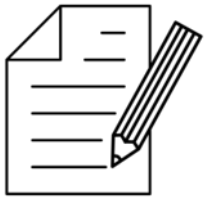

What fraction of the shape is red?

The denominator is _____ because _____

The numerator is _____ because _____

LI: I will know how to draw, identify, name and write fractions.

A fraction can be part of a set

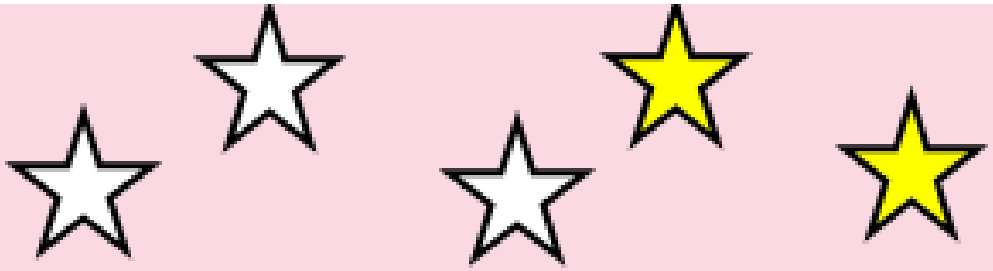

What fraction of the shapes is yellow?

The denominator is _____ because _____

The numerator is _____ because _____

LI: I will know how to draw, identify, name and write fractions.

A fraction can be a number

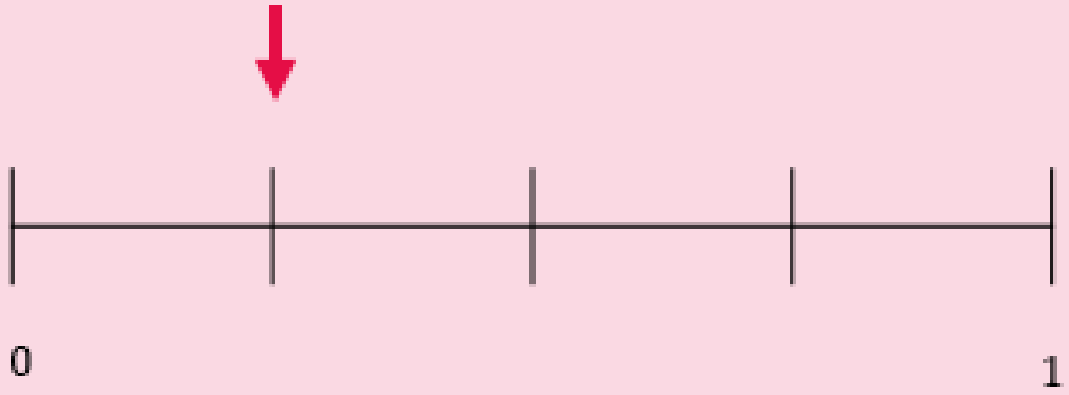

To what number is the arrow pointing?

The denominator is _____ because _____

The numerator is _____ because _____

LI: I will know how to draw, identify, name and write fractions.

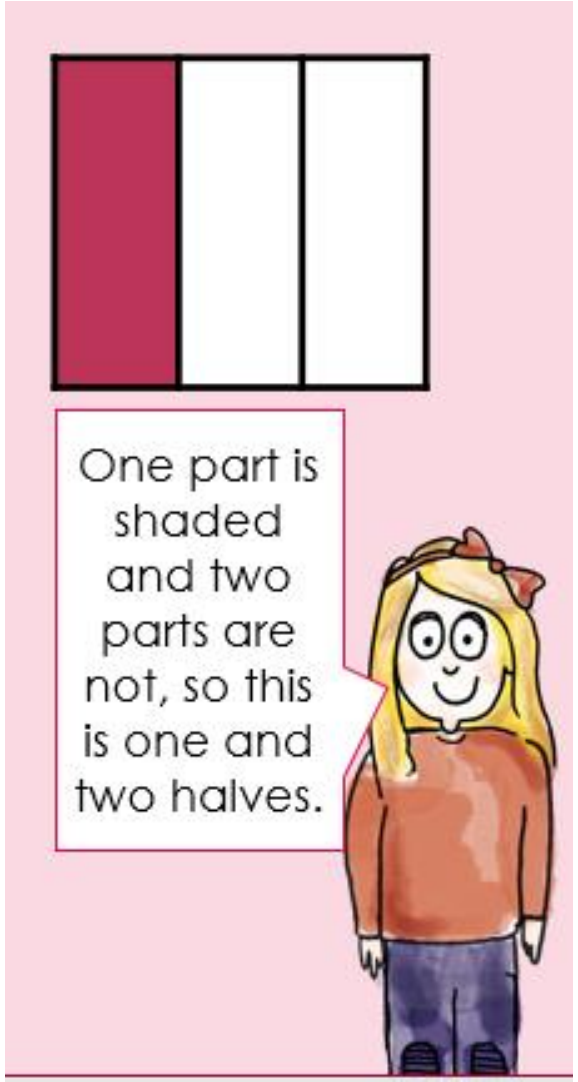

Sue is correct because……

Sue is incorrect because ….

LI: I will know how to draw, identify, name and write fractions.

A fraction can be the result of division

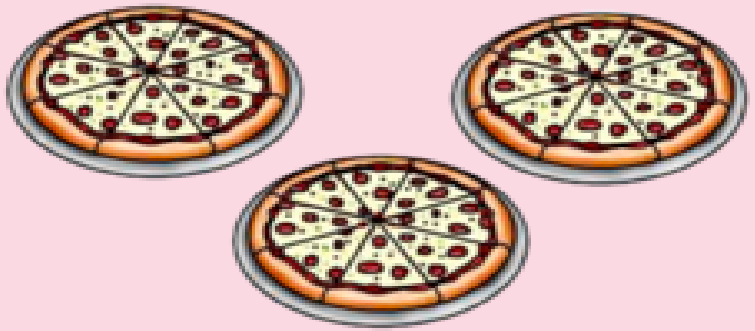

If the pizzas are shared equally between four people, what fraction does each person get?

$3 \div 4$

The denominator is _____ because _____

The numerator is _____ because _____

LI: I will know how to draw, identify, name and write fractions.

Independent task

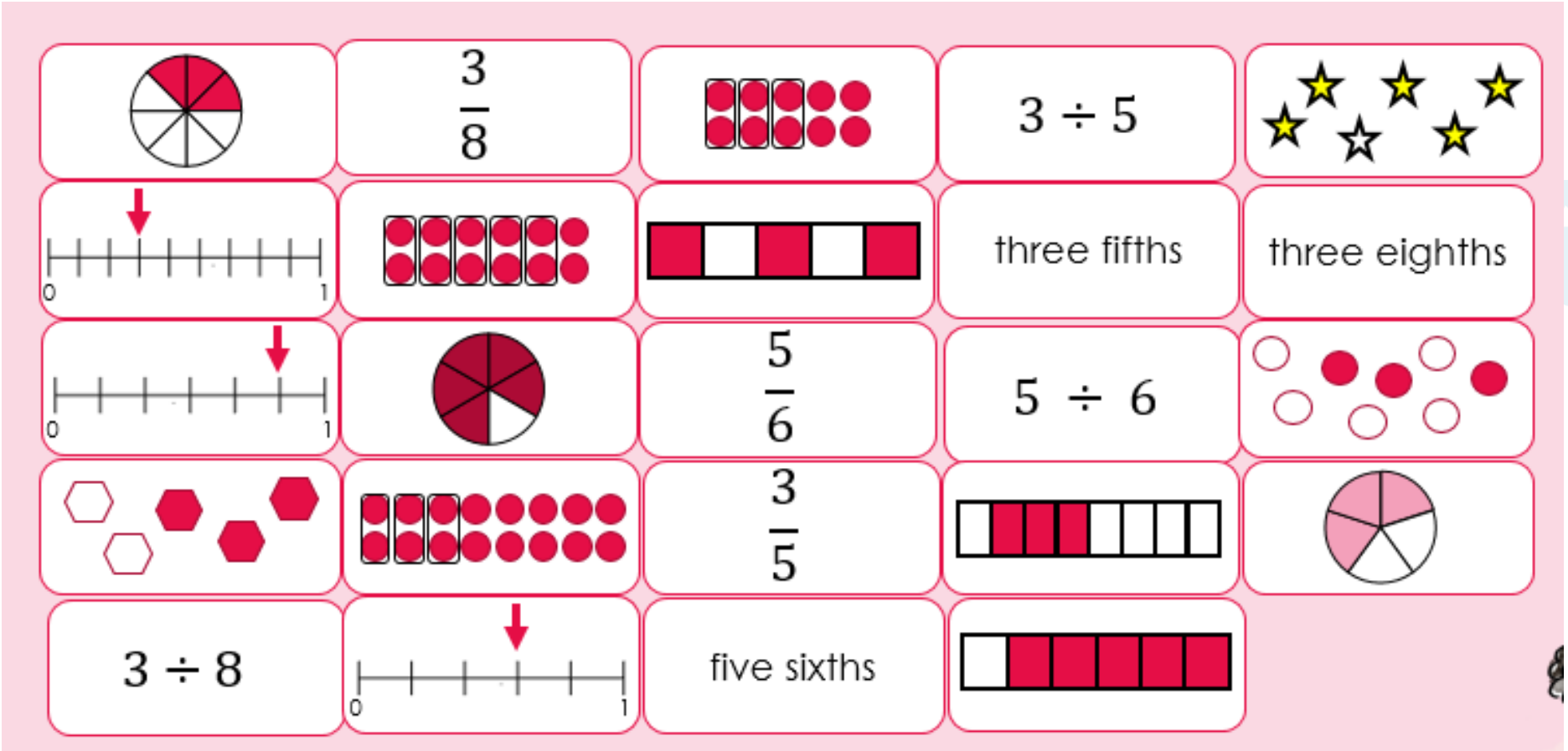