Welcome to Year 2 - maths meet.

This is a mental maths session. You will not need any resources.

Please keep your camera and microphone turned off.

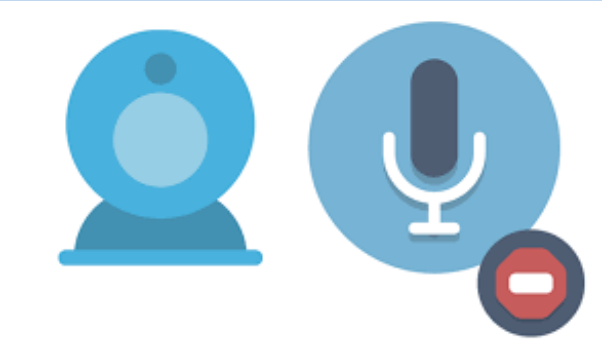

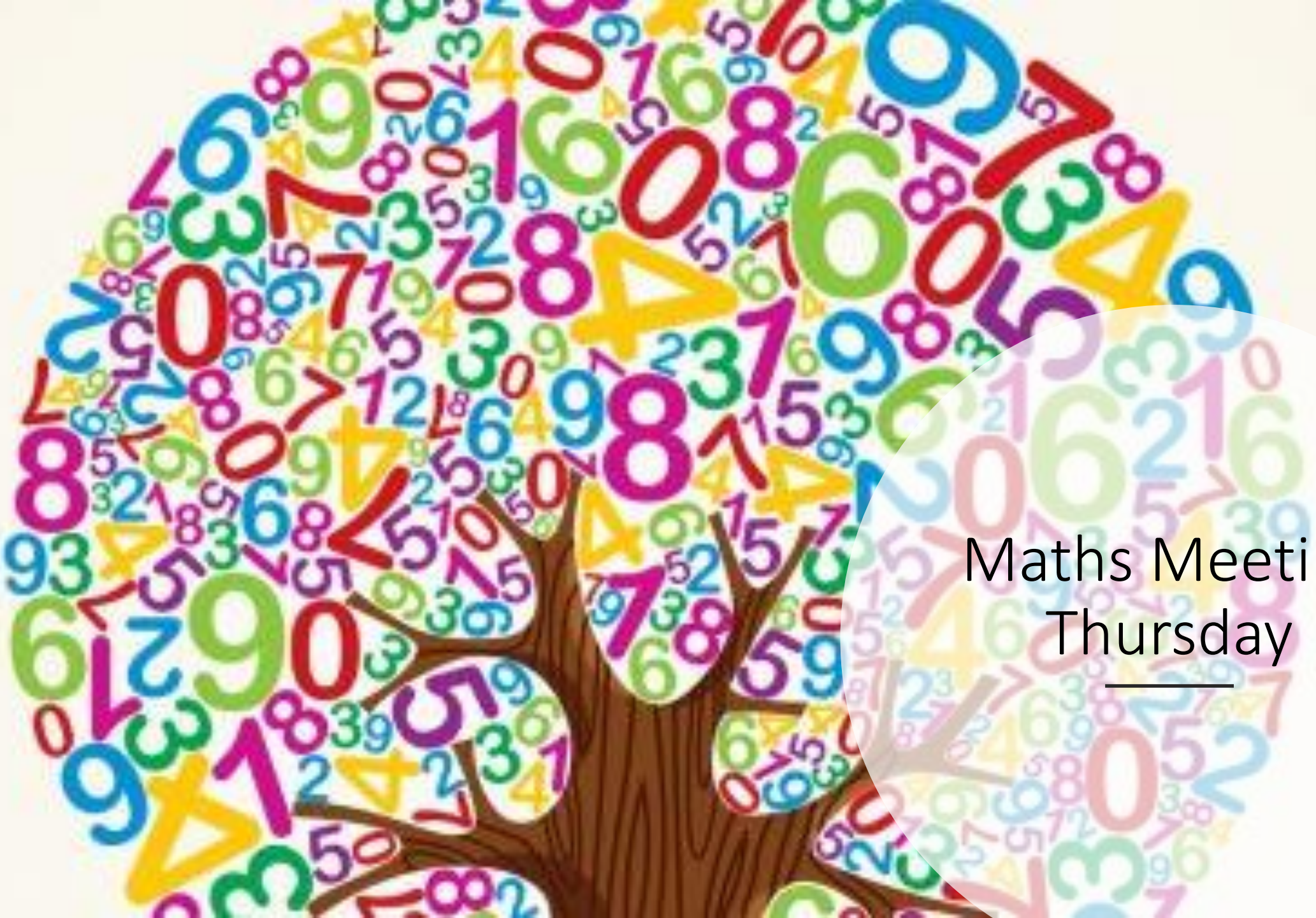

Maths Meeting Thursday

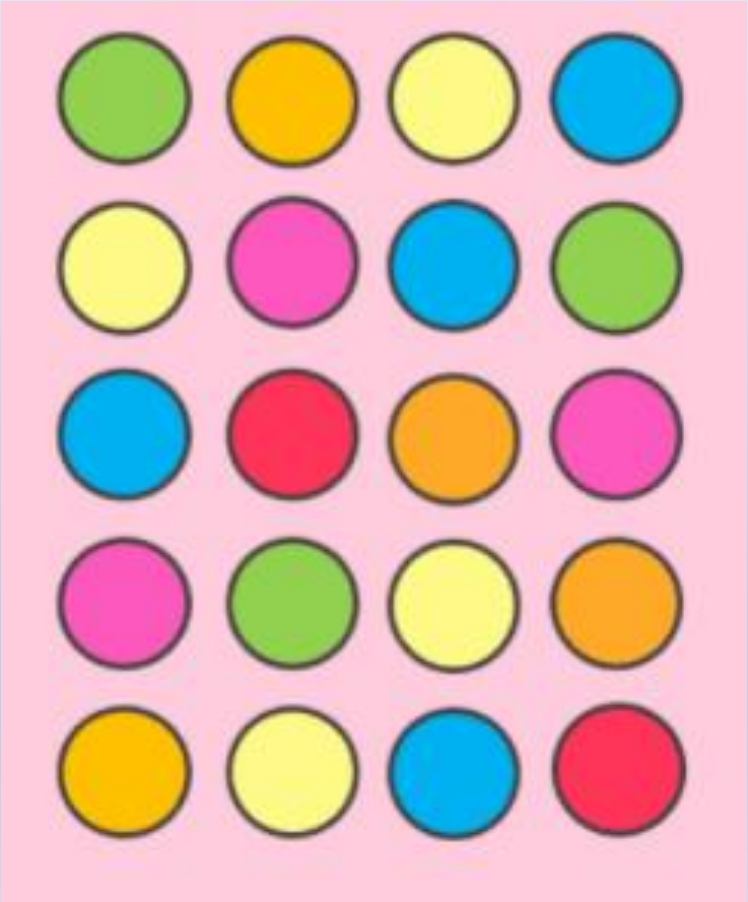

How many in this array? Can you write it as a multiplication equation?

? X ? =

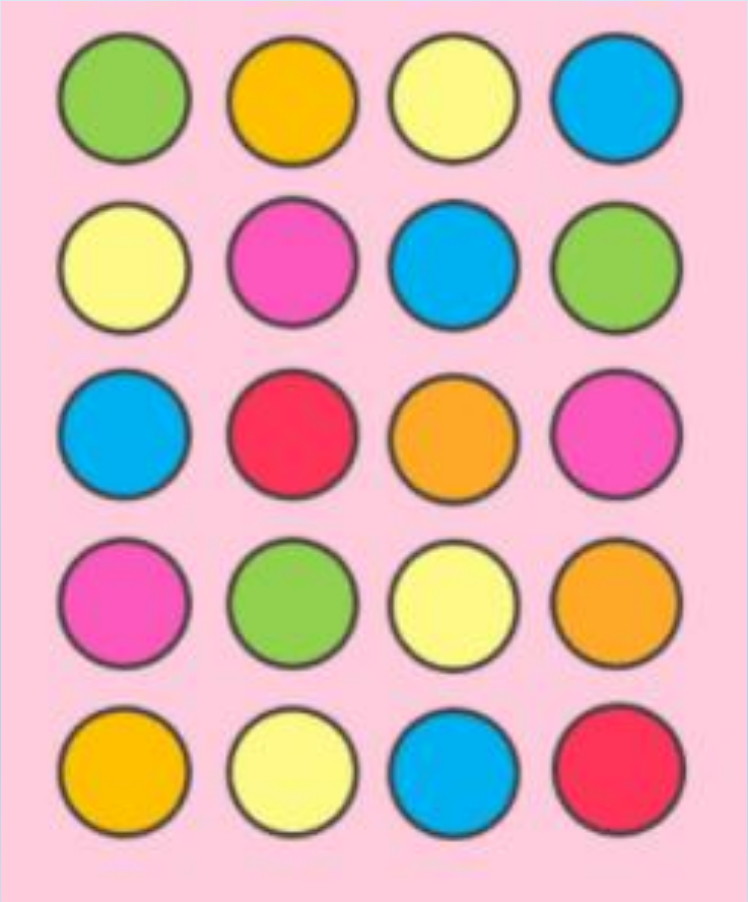

How many in this array? Can you write it as a multiplication equation?

5 X 4 = 20

Which is the odd one out and why?

10 16 3

What sort of calculations are these?

13	12	19	14
1 +	3 +	2 +	3 +

They are addition using column addition.
Can you work out the answers?

- Say all pairs of numbers which make 10.

0 + ? = 10

1 + ? = 10

2 + ? = 10

3 +

4 +

5 +

6 +

7 +

8 +

9 +

10 +

- Add 43 and 7.
  - 500
- Take away 1 from 51.
  - 50
- What is 10 + 10 + 10 + 10 + 10?
  - 50
- What is 1 more than 49?
  - 50
- What do you notice about the answers?

What is the time on these clocks?

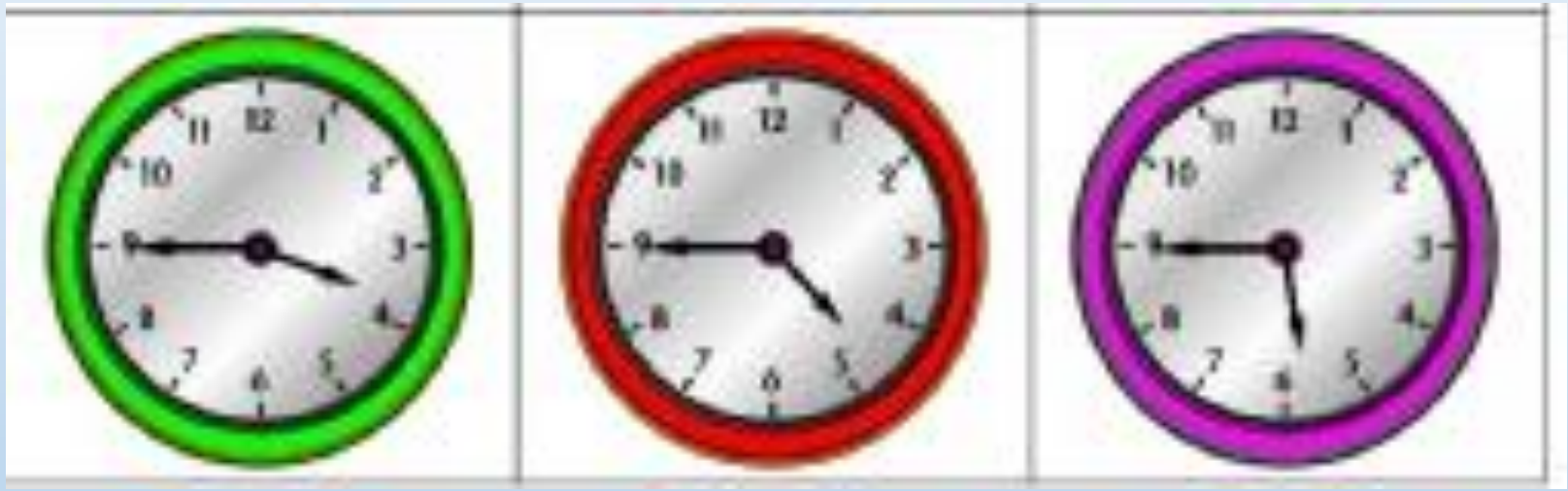

Fractions - which is correct?

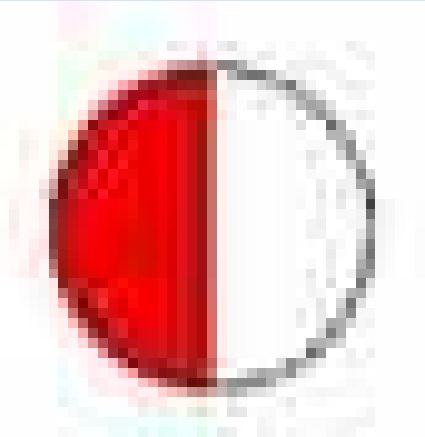

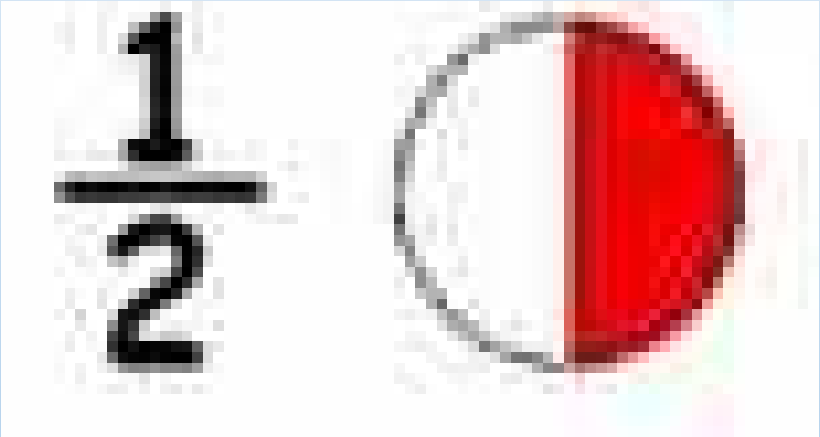

Time:	Activity	Type:
09:00: 09:30	Mindfulness	MyOnTT Rockstars
09:30 – 10:20	Phonics	Live Teams meeting
Break 10:20 – 10:35		
10:35 – 11:45	English, Guided Reading and handwriting	Live Teams meeting
11:45 - 12:00	Independent Task	MyOn/RWI books TTrockstars
Lunch 12:00 – 12:45		
12:45 – 1:50	Maths Meet and Maths	Live Teams meeting
1:50 -2.30	Religious Education	Live Teams meeting
2:30 – 2.55	Singing assembly	Live Teams meeting